Check Your Change from £10

Check the change the shopkeeper has given you.
Is it the correct amount, or have they made a mistake?

You buy	You pay	Your change	Correct or incorrect?	Correct change required
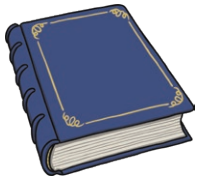 £8.99	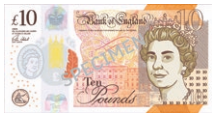	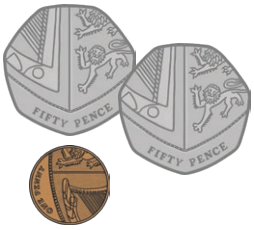		
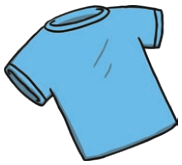 £9.75	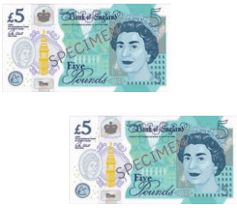	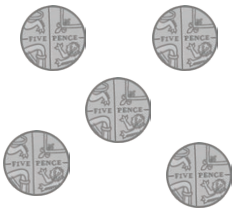		
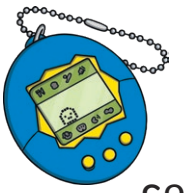 £9.10	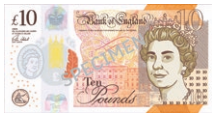	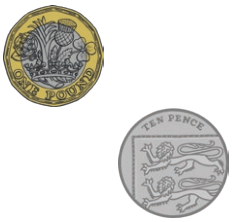		
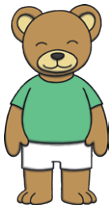 £8.50	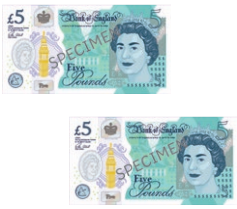	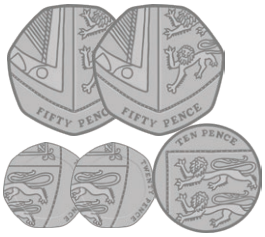		
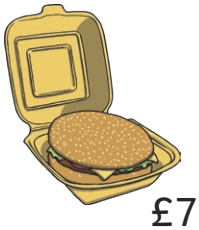 £7.50	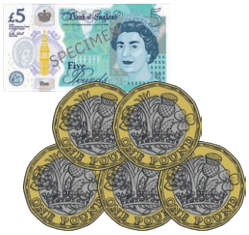	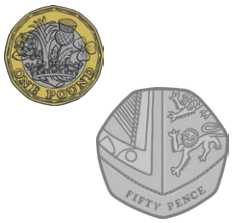		

Check Your Change from £10

Check the change the shopkeeper has given you.
Is it the correct amount, or have they made a mistake?

You buy	You pay	Your change	Correct or incorrect?	Correct change required
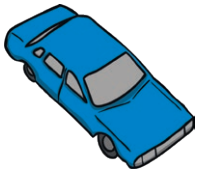 £7.50	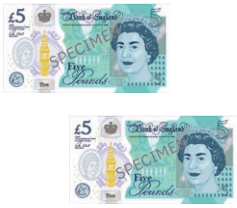	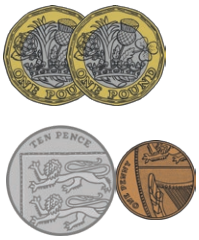		
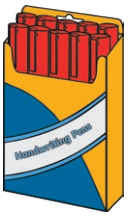 £8.99	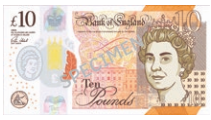	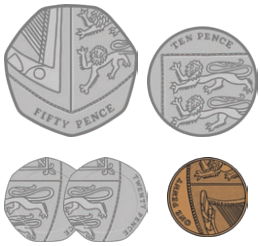		
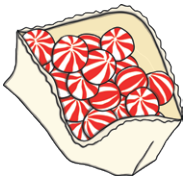 £9.62	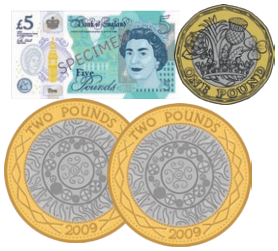	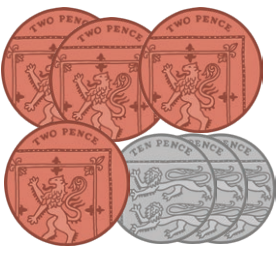		
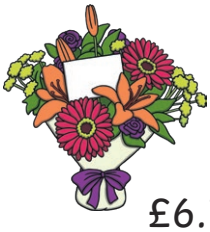 £6.79	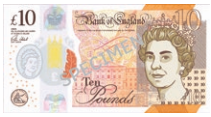	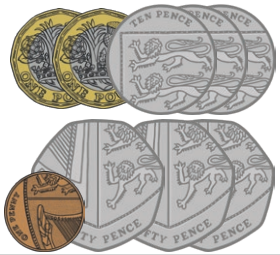		
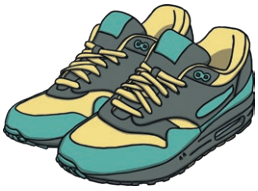 £9.85	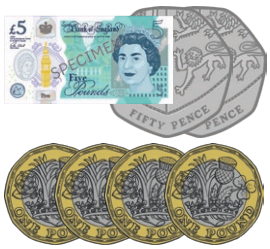	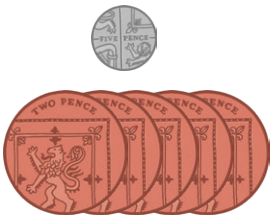		